Mystery Money Grid

Can you work out what the missing coins are?

	£0.16	£0.14	£0.12	£0.16	£0.13	£0.17
£0.24	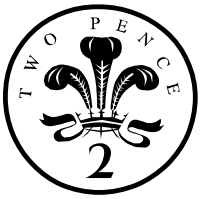		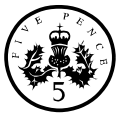	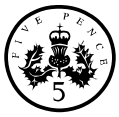	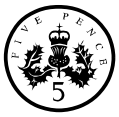	
£0.15		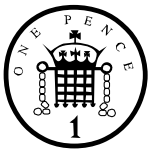	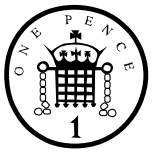	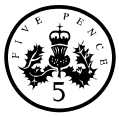		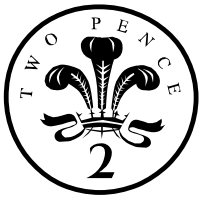
£0.14	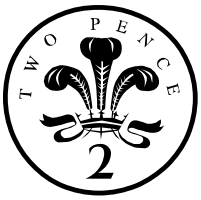	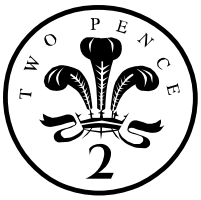	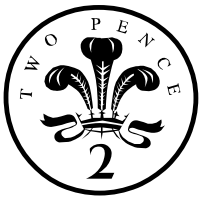		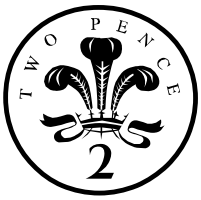	
£0.10	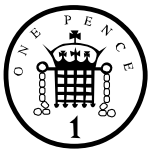	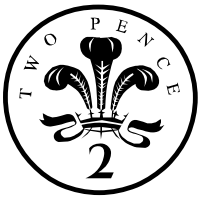	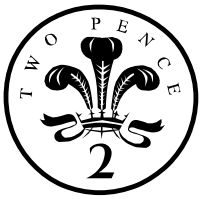		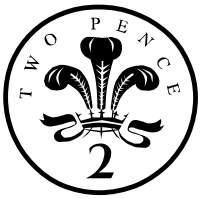	
£0.09		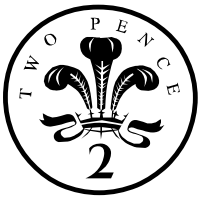	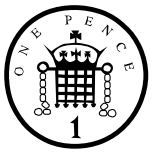	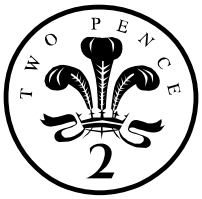		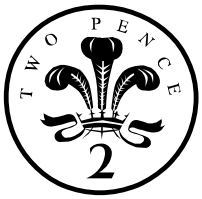
£0.16	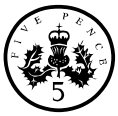	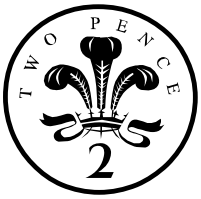	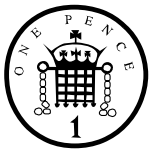		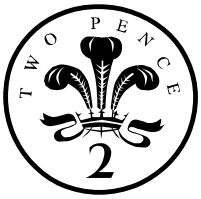	

interactiveResources
www.interactive-resources.co.uk

Mystery Money Grid

Can you work out what the missing coins are?

	£0.16	£0.14	£0.12	£0.16	£0.13	£0.17
£0.24	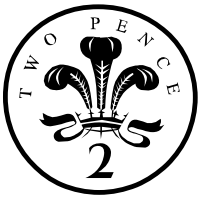	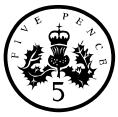	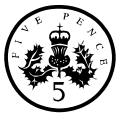	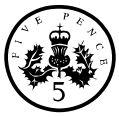	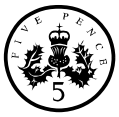	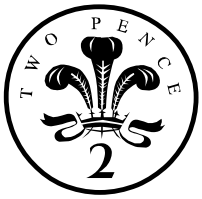
£0.15	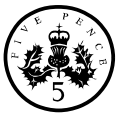	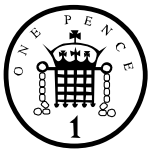	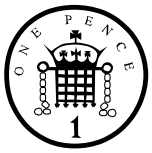	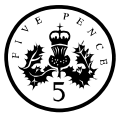	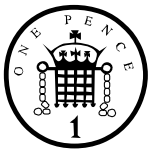	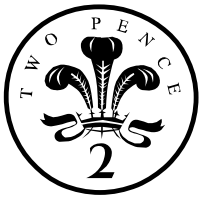
£0.14	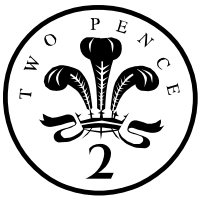	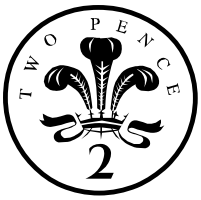	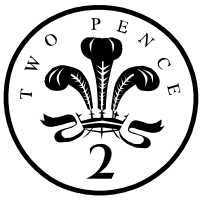	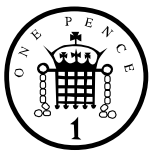	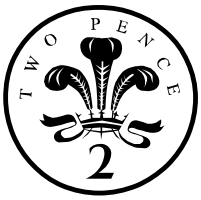	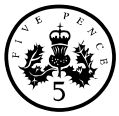
£0.10	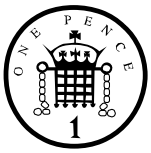	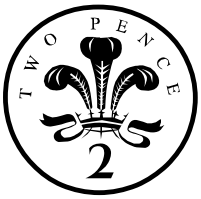	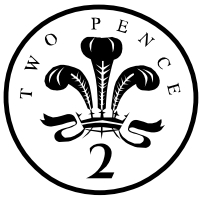	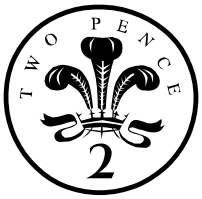	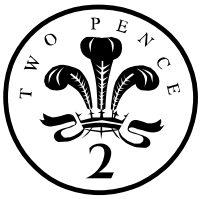	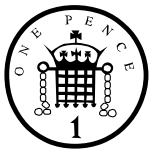
£0.09	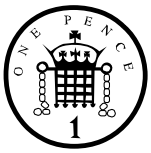	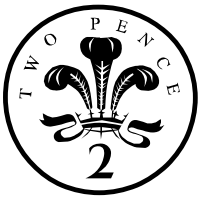	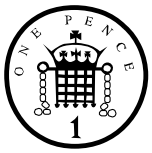	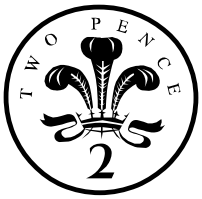	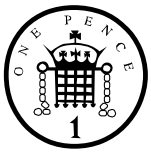	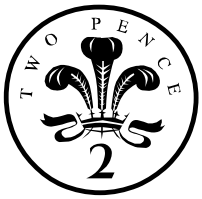
£0.16	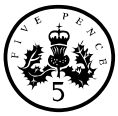	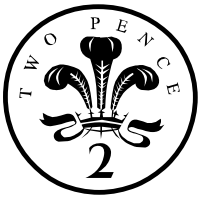	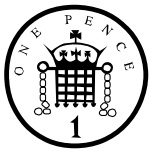	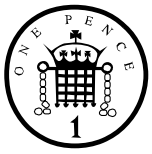	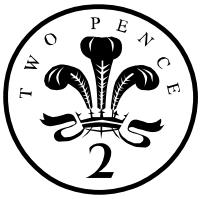	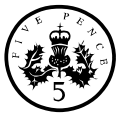

interactiveResources
www.interactive-resources.co.uk