Mystery Money Grid

Can you work out what the missing coins are?

	£1.44	£0.91	£0.69	£1.80	£0.50	£0.93
£0.97		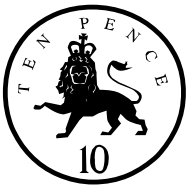		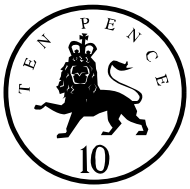	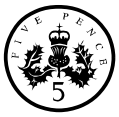	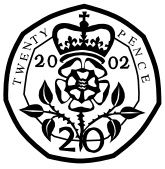
£1.73	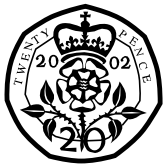		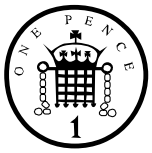		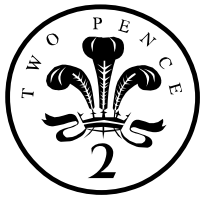	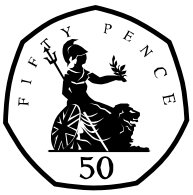
£0.45			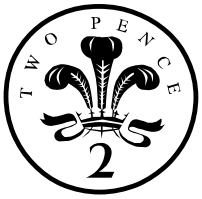	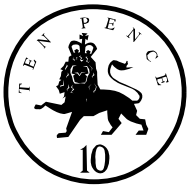	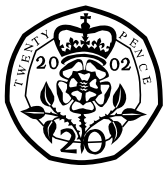	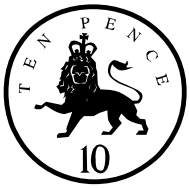
£1.33	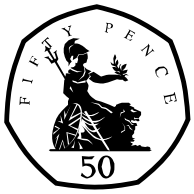	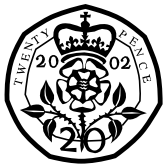		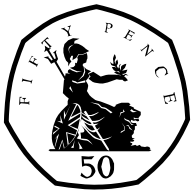		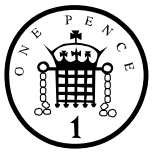
£1.06		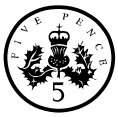		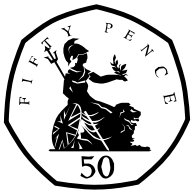	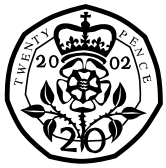	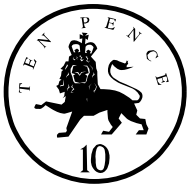
£0.73	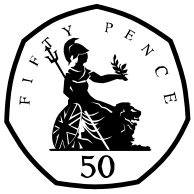	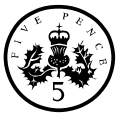		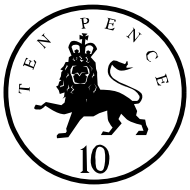		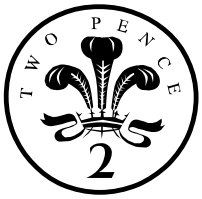

interactiveResources
www.interactive-resources.co.uk

Mystery Money Grid

Can you work out what the missing coins are?

	£1.44	£0.91	£0.69	£1.80	£0.50	£0.93
£0.97	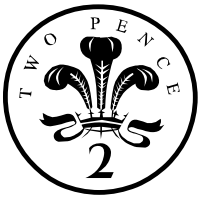	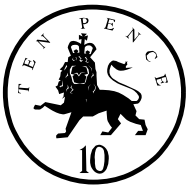	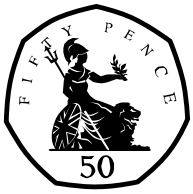	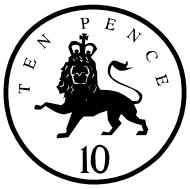	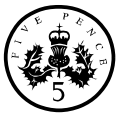	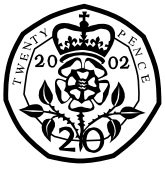
£1.73	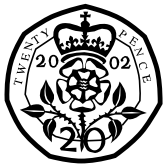	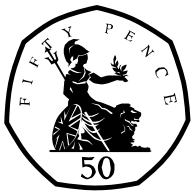	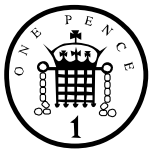	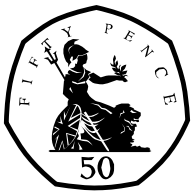	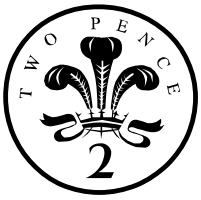	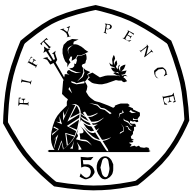
£0.45	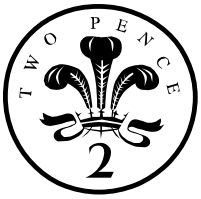	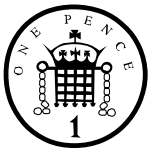	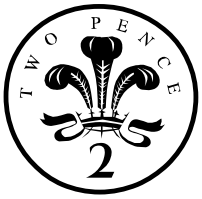	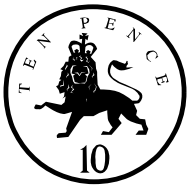	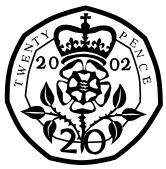	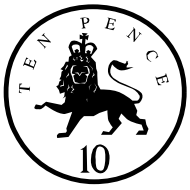
£1.33	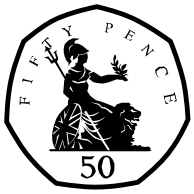	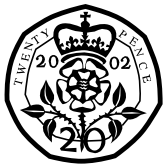	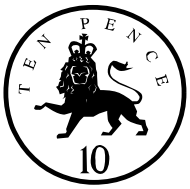	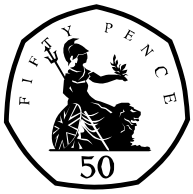	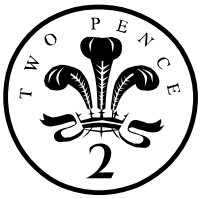	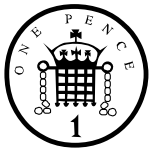
£1.06	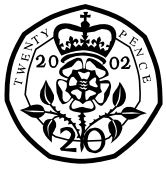	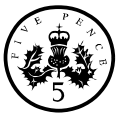	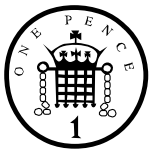	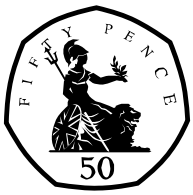	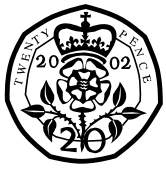	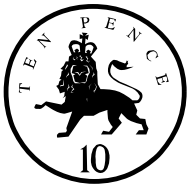
£0.73	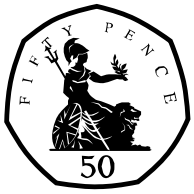	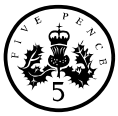	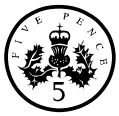	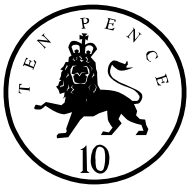	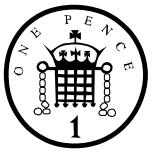	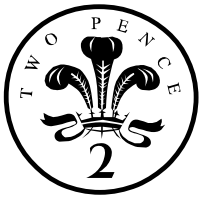

interactiveResources
www.interactive-resources.co.uk