Mystery Money Grid

Can you work out what the missing coins are?

	£0.23	£0.46	£0.77	£0.48	£0.49	£0.54
£0.27	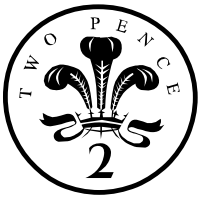		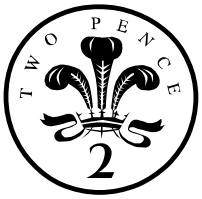	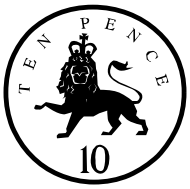	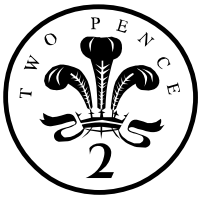	
£0.63	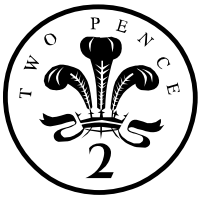	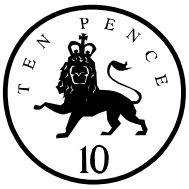		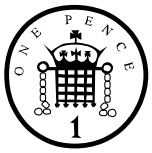		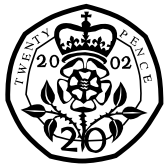
£0.55	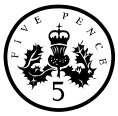		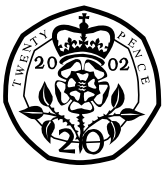		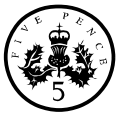	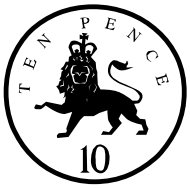
£0.25			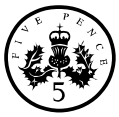	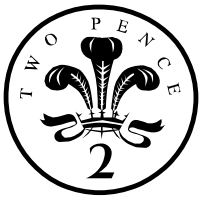	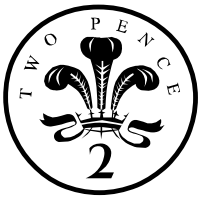	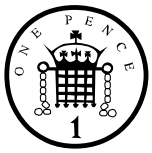
£0.73	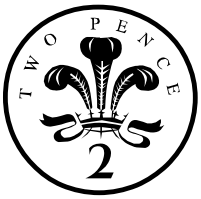	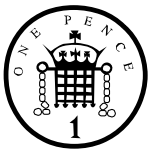	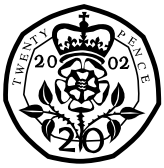	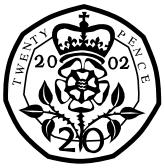		
£0.54			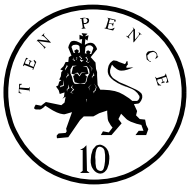	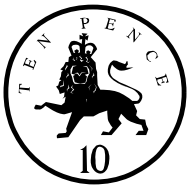	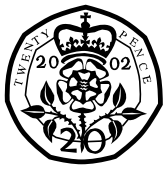	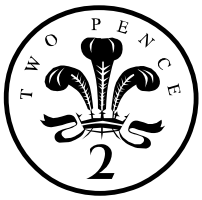

interactiveResources
www.interactive-resources.co.uk

Mystery Money Grid

Can you work out what the missing coins are?

	£0.23	£0.46	£0.77	£0.48	£0.49	£0.54
£0.27	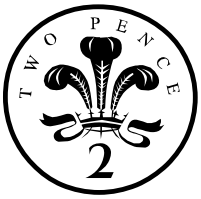	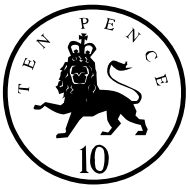	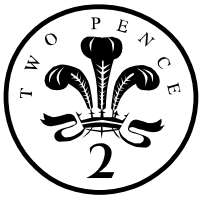	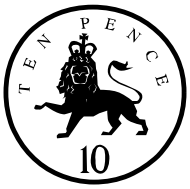	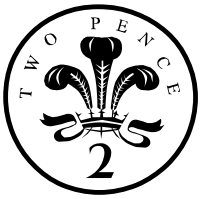	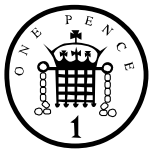
£0.63	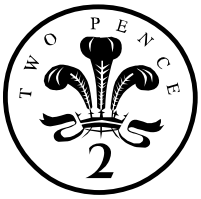	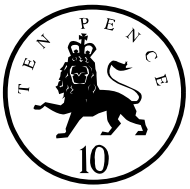	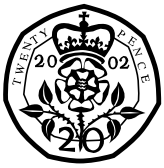	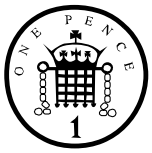	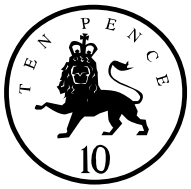	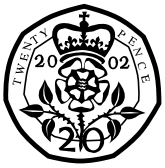
£0.55	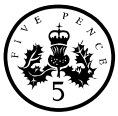	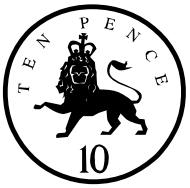	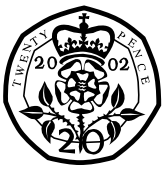	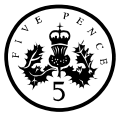	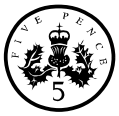	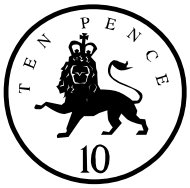
£0.25	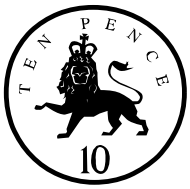	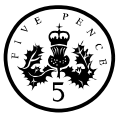	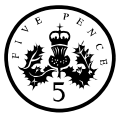	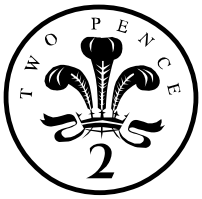	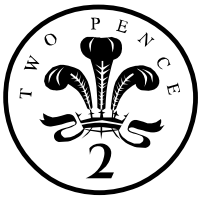	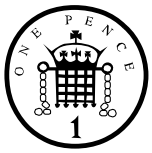
£0.73	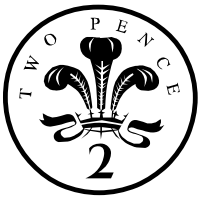	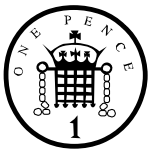	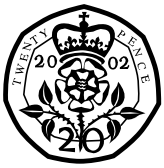	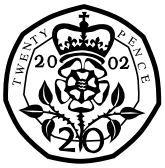	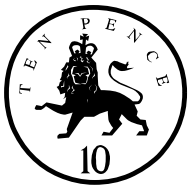	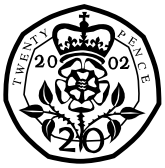
£0.54	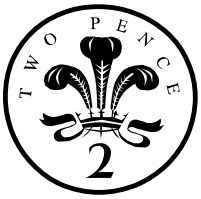	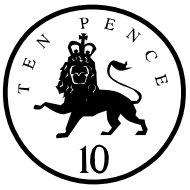	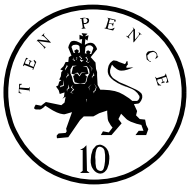	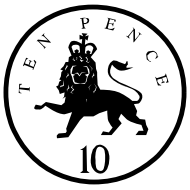	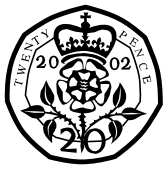	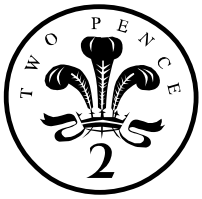

interactiveResources
www.interactive-resources.co.uk